Released Form

North Carolina READY End-of-Grade Assessment Mathematics

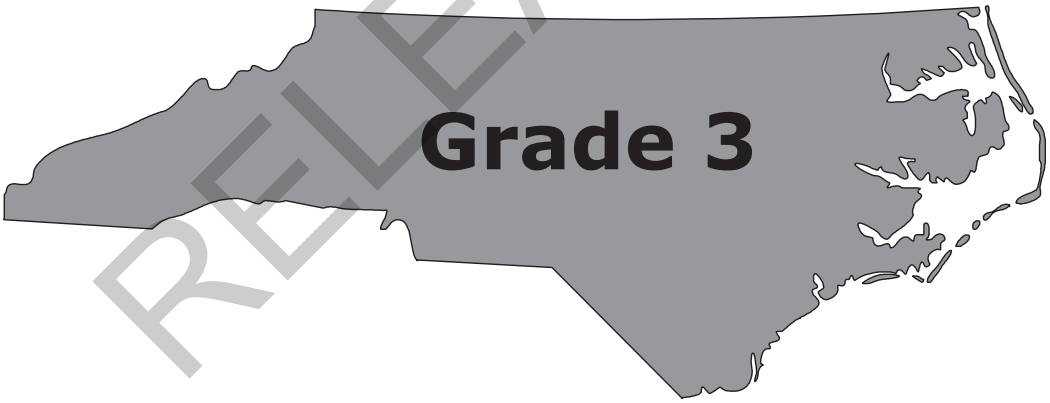

RELEASED

Student Booklet

Academic Services and Instructional Support
Division of Accountability Services

Copyright © 2013 by the North Carolina Department of Public Instruction. All rights reserved.

Sample Questions

S1 Which number is the smallest?

A 51

B 62

C 73

D 84

S2 What is 3 + 4?

A 5

B 6

C 7

D 8

RELEASED

1 Tammy has 6 vases of tulips. There are 9 tulips in each vase. What is the total number of tulips in the vases?

A 15

B 36

C 54

D 63

2 What number is the solution to the equation below?

$$3 = \Delta \div 9$$

A 3

B 12

C 18

D 27

3 Sally ran 2 miles each day for 4 days. Then she ran 3 miles each day for the next 4 days. How many miles did Sally run altogether in the 8 days?

A 12

B 17

C 20

D 24

RELEASED

4 Kim and Sara sold bags of cookies.

- Each bag had 8 cookies.
- Kim sold 4 bags of cookies.
- Sara sold 5 bags of cookies.

What is the total number of cookies Kim and Sara sold?

A 72

B 60

C 52

D 17

5 Mary bought 9 boxes of pencils. There are 50 pencils in each box. What is the total number of pencils Mary bought?

A 59

B 450

C 590

D 4,500

RELEASED

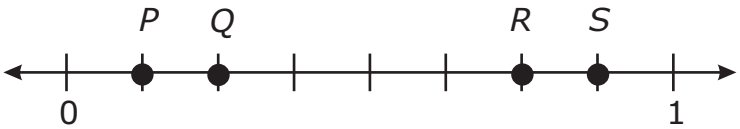

6 At which point is $\frac{3}{4}$ located on the number line?

A *P*

B *Q*

C *R*

D *S*

7 There are 8 children on the playground. One-fourth of the children are on the swings. In which fraction model does the shaded part represent the children who are on the swings?

A

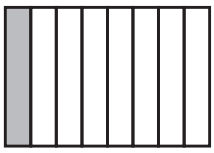

B

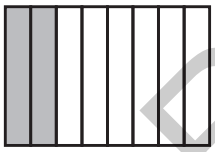

C

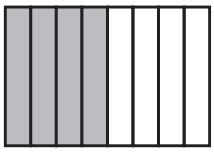

D

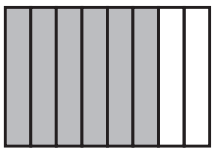

RELEASED

8 The bus schedule below has some missing times. The same amount of time passes between each bus.

Bus Times
3:05
3:20
3:35
?
4:05
?
4:35

What are the missing times in the table?

A 3:40 and 4:10

B 3:45 and 4:15

C 3:50 and 4:20

D 3:55 and 4:25

RELEASED

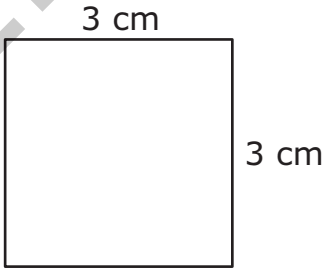

9 What is the area of this figure?

A 6 square cm

B 9 square cm

C 12 square cm

D 18 square cm

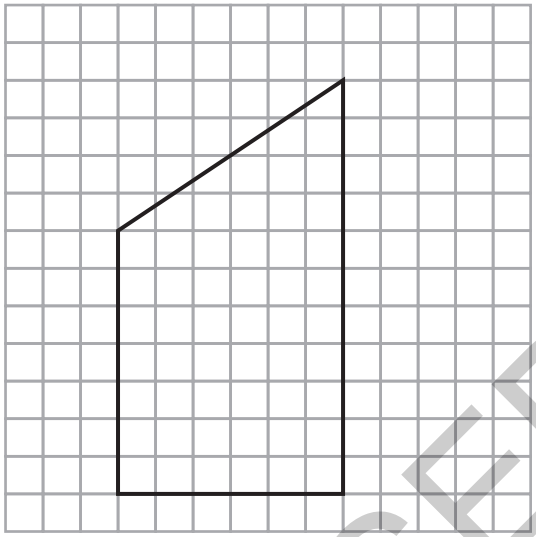

10 Which category describes the figure shown below?

A trapezoid

B rectangle

C hexagon

D rhombus

RELEASED

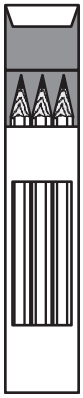

11 At the store, one package of 3 pencils costs $1.

Anna spent $7 on pencils. How many pencils did Anna buy?

A 7

B 10

C 11

D 21

12 Which value for *N* makes the equation correct?

$$N \div 7 = 9$$

A 81

B 63

C 54

D 45

RELEASED

13 There are 24 boxes. Two of the boxes are empty. Each of the other boxes contains 2 erasers. How many erasers are there altogether?

A 22

B 24

C 44

D 48

14 What is the value of n in the equation $267 + n = 613$?

A 346

B 354

C 446

D 454

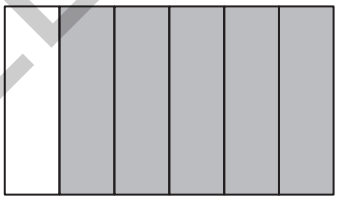

15 What fraction of the figure is shaded?

A $\frac{1}{6}$

B $\frac{3}{4}$

C $\frac{1}{5}$

D $\frac{5}{6}$

RELEASED

16 Which fraction is equal to 1?

A $\frac{1}{4}$

B $\frac{4}{1}$

C $\frac{4}{3}$

D $\frac{4}{4}$

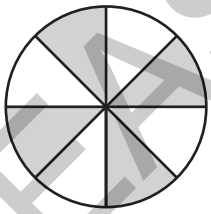

17 Jenna shaded $\frac{4}{8}$ of the circle below.

What is another way to name the fraction of the figure that is shaded?

A $\frac{1}{2}$

B $\frac{1}{3}$

C $\frac{1}{4}$

D $\frac{1}{8}$

RELEASED

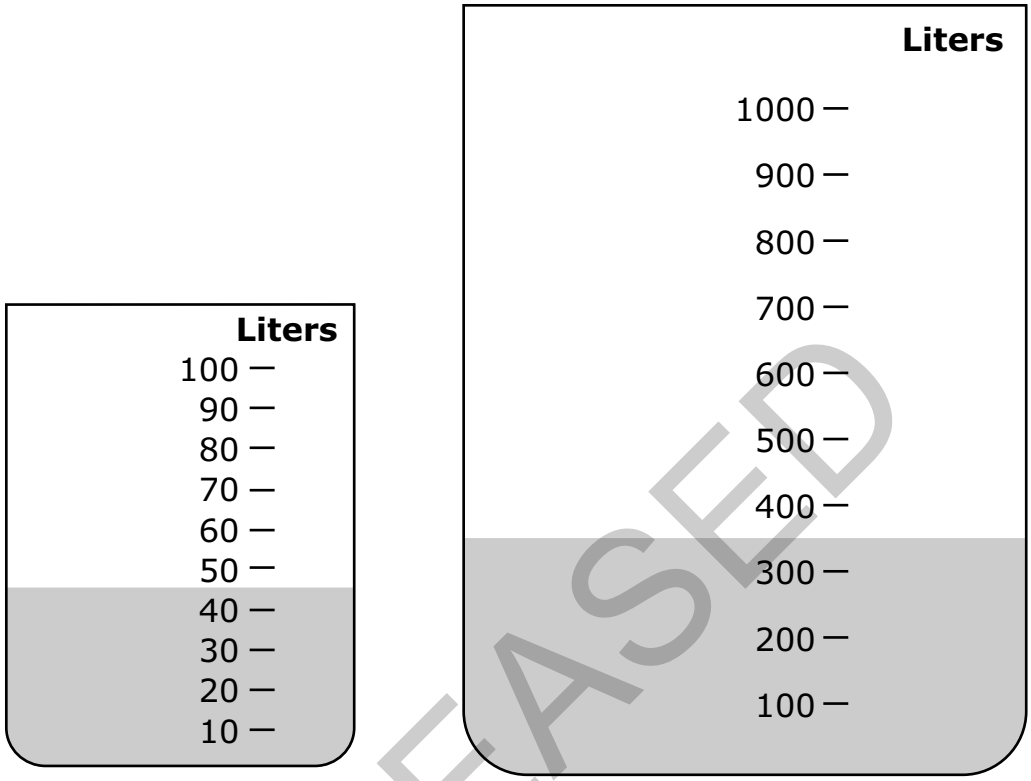

18 A company used the amounts of liquid shown below.

What is the total amount of liquid the company used?

A 305 liters

B 340 liters

C 395 liters

D 450 liters

RELEASED

19 Mr. Sim's yard has 4 sides.

- The distance around the yard is 176 feet.
- Three sides of his yard measure 48 feet, 37 feet, and 56 feet.

How long is the fourth side?

A 141 feet

B 85 feet

C 35 feet

D 21 feet

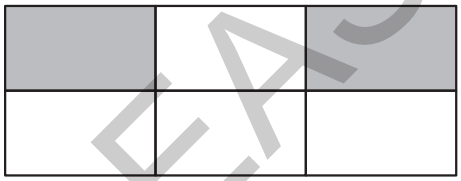

20 What fraction of the area of the model below is shaded?

A $\frac{1}{3}$

B $\frac{1}{4}$

C $\frac{2}{4}$

D $\frac{2}{5}$

RELEASED

21 Gina has a total of 32 marbles.

- She has an equal number of pink, yellow, green, and white marbles.
- She will put the marbles into 2 cups.
- She will put an equal number of each color marble into each cup.

How many ***green*** marbles will be in each cup?

A 2

B 4

C 6

D 8

22 A print shop has an order for 902 signs. The shop has already printed 705 signs. How many more signs does the print shop need to print to complete the order?

A 107

B 197

C 203

D 207

RELEASED

This is the end of the calculator inactive test questions.

Directions:

1. **Look back over your answers for the calculator inactive questions. You will not be able to go back and work on these questions once you are given a calculator.**

2. **Raise your hand to let your teacher know you are ready to begin the calculator active test questions.**

3. **Do not begin work on the calculator active test questions until your teacher has given you a calculator.**

RELEASED

STOP

23 Which expression is equal to 12 × 5?

A 2 + (10 × 5)

B (6 + 5) × (6 + 5)

C (6 × 5) + (6 × 5)

D (10 + 5) × (2 + 5)

24 Mrs. Parrish has 3 sisters.

- She mailed 2 cards to each of her sisters in October.
- She mailed 4 cards to each of her sisters in November.
- The expression (2 × 3) + (4 × 3) could be used to find the total number of cards Mrs. Parrish mailed to her sisters.

Which expression shows another way to find the total number of cards Mrs. Parrish mailed to her sisters?

A 2 × 3 + 7

B (2 + 3) × 4

C 3 × 2 + 4

D 3 × (2 + 4)

RELEASED

25 Which rule can be used to create the following list of numbers?

101, 114, 127, 140, 153, 166, 179

A Add 13.

B Add 14.

C Add 78.

D Add 79.

26 John counted 4 dollar bills and 384 pennies. To the nearest dollar, how much money did John count?

A $4

B $5

C $7

D $8

RELEASED

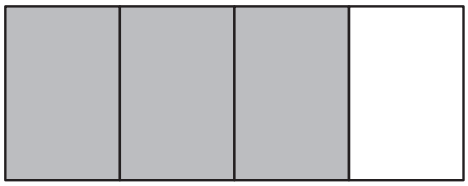

27 Jim is planting flowers in the garden shown below. He has already planted flowers in the sections that are shaded.

What fraction of Jim's garden still needs flowers to be planted?

A $\frac{1}{4}$

B $\frac{1}{3}$

C $\frac{2}{3}$

D $\frac{3}{4}$

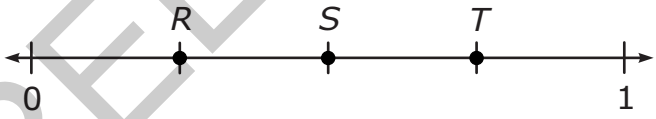

28 The number line below is divided into equal parts.

What is the distance from *R* to *T* on the number line?

A $\frac{1}{4}$

B $\frac{1}{3}$

C $\frac{2}{4}$

D $\frac{3}{4}$

RELEASED

29 Third-graders chose their favorite type of book. Which graph shows that 6 more students chose science than chose history?

A

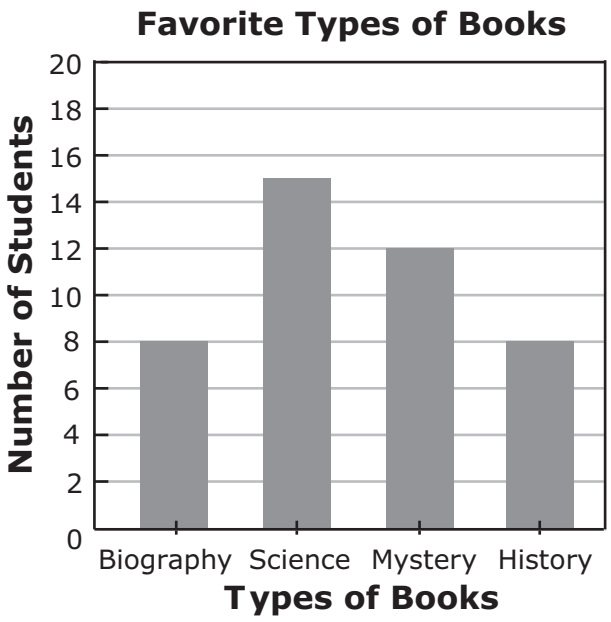

B

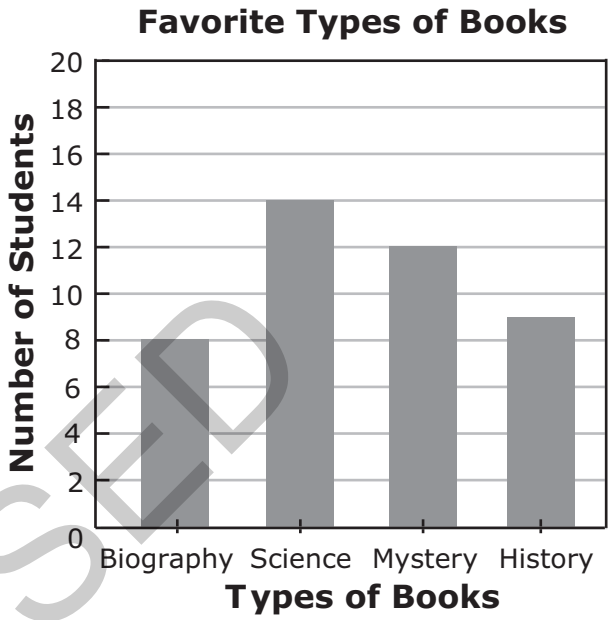

C

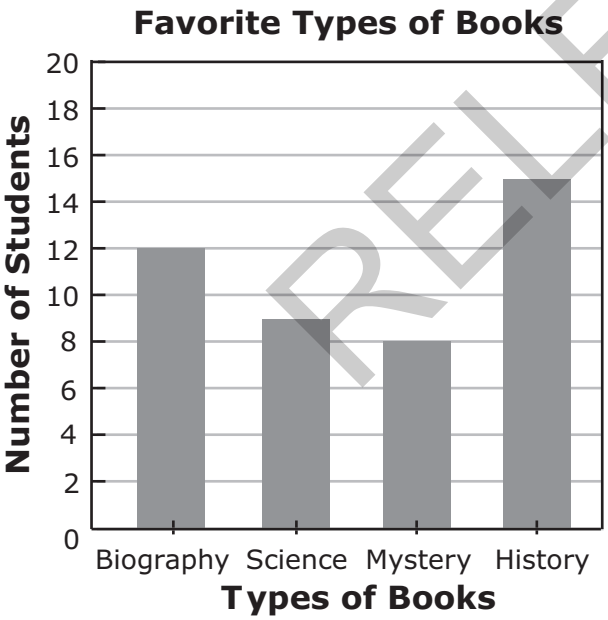

D

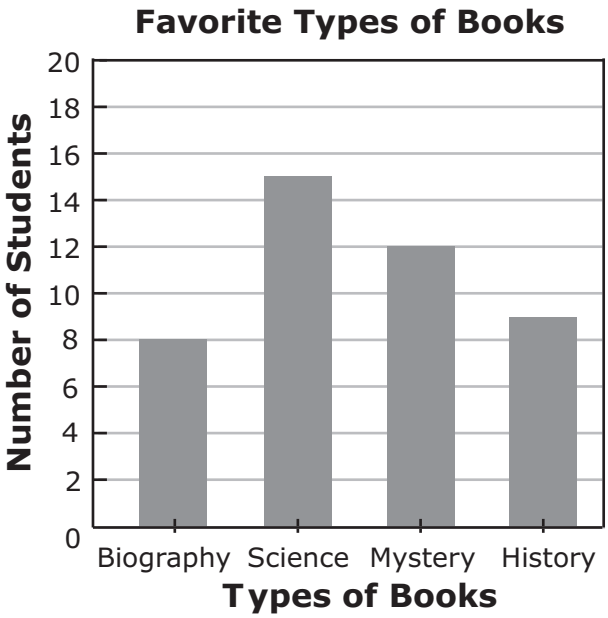

RELEASED

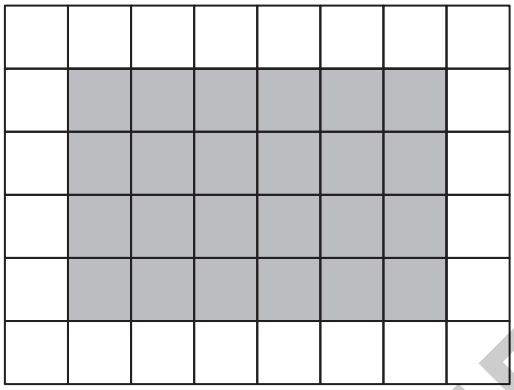

30 Kyle found the area of the shaded part of the figure by counting the total number of shaded tiles.

What other way could he have found the area?

A by multiplying 6 and 4

B by multiplying 4 and 4

C by adding 6 and 4

D by adding 4 and 4

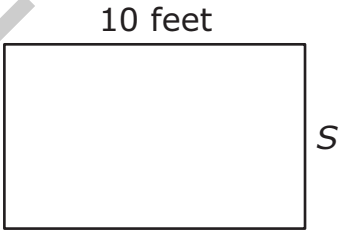

31 A rectangular room has a perimeter of 36 feet. One side is 10 feet long.

How long is side *S*?

A 6 feet

B 8 feet

C 16 feet

D 26 feet

RELEASED

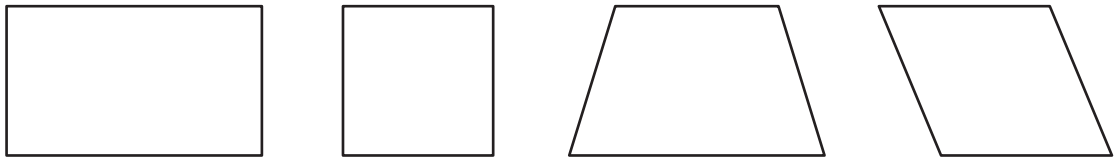

32 Four polygons are shown below.

Which statement is true?

A All four polygons are rhombuses.

B All four polygons are squares.

C All four polygons are rectangles.

D All four polygons are quadrilaterals.

33 Pam's grandparents pay Pam to help them each week.

- They pay her $12 each week to mow their yard.
- They pay her $2 each week to wash their dog.

Which expression shows how much Pam's grandparents will pay her in 7 weeks?

A $(12 + 7) + (12 \times 2)$

B $(2 \times 7) + (12 \times 2)$

C $(12 \times 7) + (2 \times 7)$

D $(12 + 7) \times (2 + 7)$

RELEASED

34 Which expression can be used to find the value of *n* in the table below?

Input	Output
3	9
4	12
5	15
6	*n*
7	21

A 6×3

B $6 + 3$

C $6 + 6$

D 6×6

35 What rule is used to make the pattern below?

72, 64, 56, 48, 40, . . .

A Add 8 each time.

B Subtract 8 each time.

C Multiply by 8 each time.

D Divide by 8 each time.

RELEASED

36 One-fourth of a garden is planted with potatoes. One-half of the garden is planted with corn. Another one-fourth of the garden is planted with carrots. Which choice shows how the garden could be planted?

A

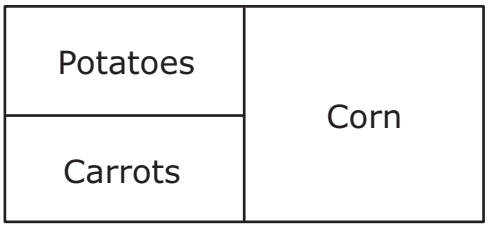

B

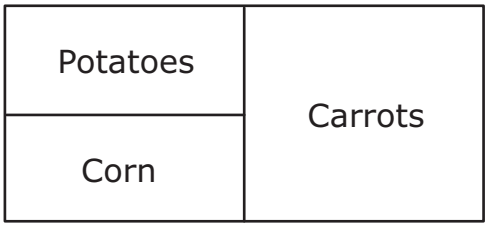

C

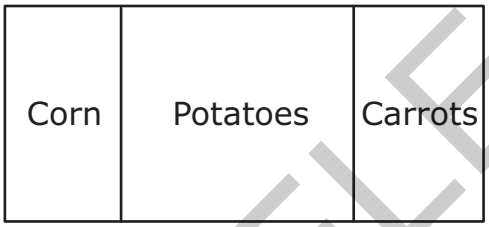

D

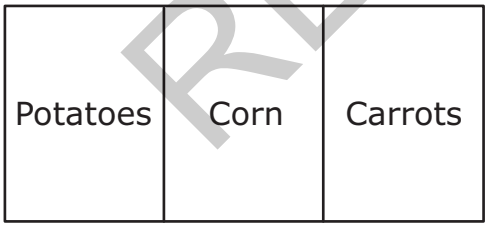

RELEASED

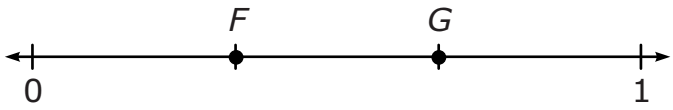

37 What is the distance from 0 to point *G* on the number line below?

A $\frac{1}{2}$

B $\frac{1}{3}$

C $\frac{2}{3}$

D $\frac{2}{2}$

RELEASED

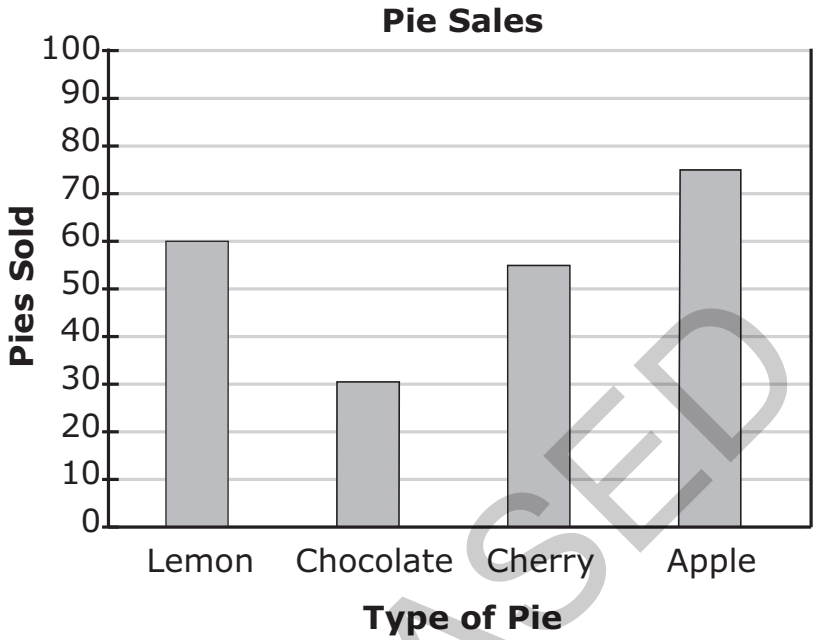

38 The graph below shows the number of each type of pie sold at the bakery last month.

How many fewer chocolate pies were sold than apple pies?

A 40

B 45

C 50

D 55

RELEASED

39 Matthew measured the heights of 11 friends. The results are shown in the table below.

Height	Boys
48 in.	Josh
$48\frac{1}{2}$ in.	Adam, Kyle
50 in.	Steven, Alan, Tom
$51\frac{3}{4}$ in.	Andrew
52 in.	Mike, Robert, Jeff, Kevin

Which line plot correctly displays Matthew's data?

A

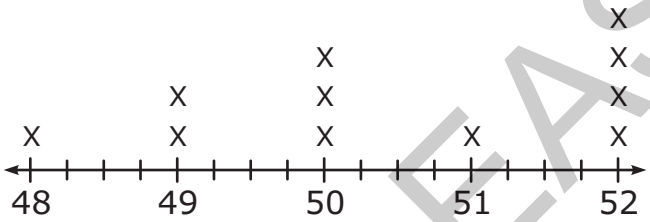

B

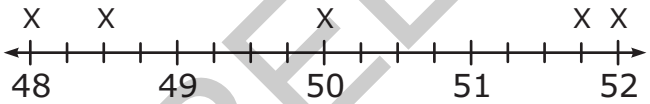

C

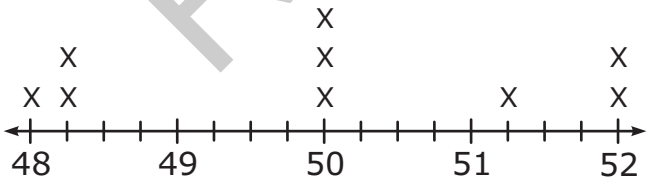

D

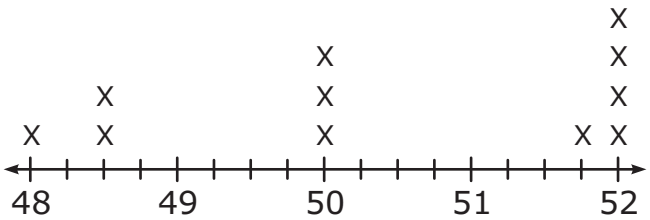

RELEASED

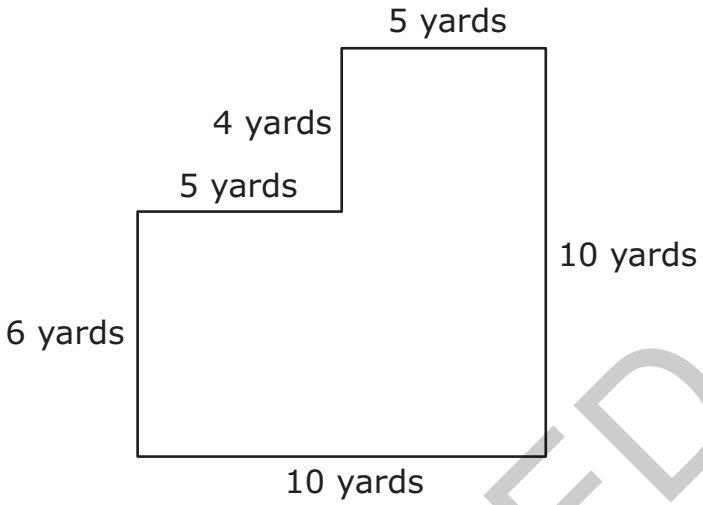

40 The figure below shows the measurements of a playground.

How can the area of the playground be calculated?

A (10 × 6) + (4 × 5)

B (10 × 10) – (5 × 5)

C (6 × 10) + (5 × 10)

D (6 × 10) + (10 × 4)

RELEASED

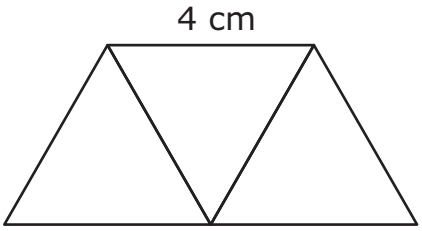

41 The polygon below is made of three triangles. The length of each side of each triangle is 4 cm.

What is the perimeter of the polygon?

A 16 cm

B 20 cm

C 24 cm

D 36 cm

RELEASED

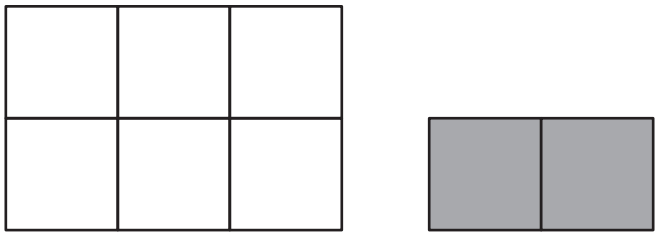

42 Kim will cover part of her kitchen floor with the rug shown in the picture below.

Kitchen Floor **Rug**

Which choice shows the greatest amount of the kitchen floor Kim can cover with the rug?

A $\frac{2}{8}$

B $\frac{6}{8}$

C $\frac{1}{6}$

D $\frac{2}{6}$

RELEASED

43 Which figure is $\frac{1}{3}$ shaded?

A

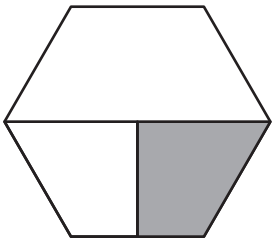

B

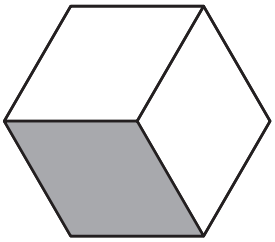

C

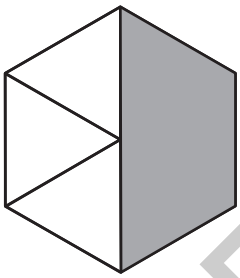

D

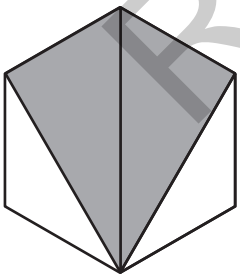

RELEASED

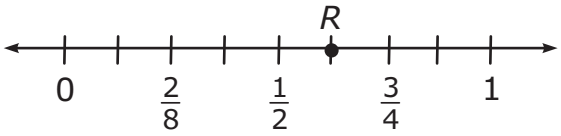

44 Which fraction could replace the *R* on the number line shown below?

A $\frac{2}{3}$

B $\frac{4}{5}$

C $\frac{5}{8}$

D $\frac{6}{8}$

RELEASED

Directions:

This is the end of the mathematics test.

1. **Put all of your papers inside your test book and close your test book.**

2. **Place your calculator on top of the test book.**

3. **Stay quietly in your seat until your teacher tells you that testing is finished.**

RELEASED

STOP

Grade 3 Math
RELEASED Form
2012–2013
Answer Key

Item Number	Type	Key	Domain
S1	MC	A	
S2	MC	C	

Calculator Inactive

Item Number	Type	Key	Domain
1	MC	C	OA — Operations and Algebraic Thinking
2	MC	D	OA — Operations and Algebraic Thinking
3	MC	C	OA — Operations and Algebraic Thinking
4	MC	A	OA — Operations and Algebraic Thinking
5	MC	B	NBT — Number and Operations in Base Ten
6	MC	C	NF — Number and Operations—Fractions
7	MC	B	NF — Number and Operations—Fractions
8	MC	C	MD — Measurement and Data
9	MC	B	MD — Measurement and Data
10	MC	A	G — Geometry
11	MC	D	OA — Operations and Algebraic Thinking
12	MC	B	OA — Operations and Algebraic Thinking
13	MC	C	OA — Operations and Algebraic Thinking
14	MC	A	NBT — Number and Operations in Base Ten
15	MC	D	NF — Number and Operations—Fractions
16	MC	D	NF — Number and Operations—Fractions
17	MC	A	NF — Number and Operations—Fractions

RELEASED

Item Number	Type	Key	Domain
18	MC	C	MD — Measurement and Data
19	MC	C	MD — Measurement and Data
20	MC	A	G — Geometry
21	MC	B	OA — Operations and Algebraic Thinking
22	MC	B	NBT — Number and Operations in Base Ten

Calculator Active

Item Number	Type	Key	Domain
23	MC	C	OA — Operations and Algebraic Thinking
24	MC	D	OA — Operations and Algebraic Thinking
25	MC	A	OA — Operations and Algebraic Thinking
26	MC	D	NBT — Number and Operations in Base Ten
27	MC	A	NF — Number and Operations—Fractions
28	MC	C	NF — Number and Operations—Fractions
29	MC	D	MD — Measurement and Data
30	MC	A	MD — Measurement and Data
31	MC	B	MD — Measurement and Data
32	MC	D	G — Geometry
33	MC	C	OA — Operations and Algebraic Thinking
34	MC	A	OA — Operations and Algebraic Thinking
35	MC	B	OA — Operations and Algebraic Thinking
36	MC	A	NF — Number and Operations—Fractions
37	MC	C	NF — Number and Operations—Fractions
38	MC	B	MD — Measurement and Data
39	MC	D	MD — Measurement and Data
40	MC	A	MD — Measurement and Data

RELEASED

Item Number	Type	Key	Domain
41	MC	B	MD — Measurement and Data
42	MC	D	G — Geometry
43	MC	B	G — Geometry
44	MC	C	NF — Number and Operations—Fractions

Item Types:
MC = multiple choice

RELEASED